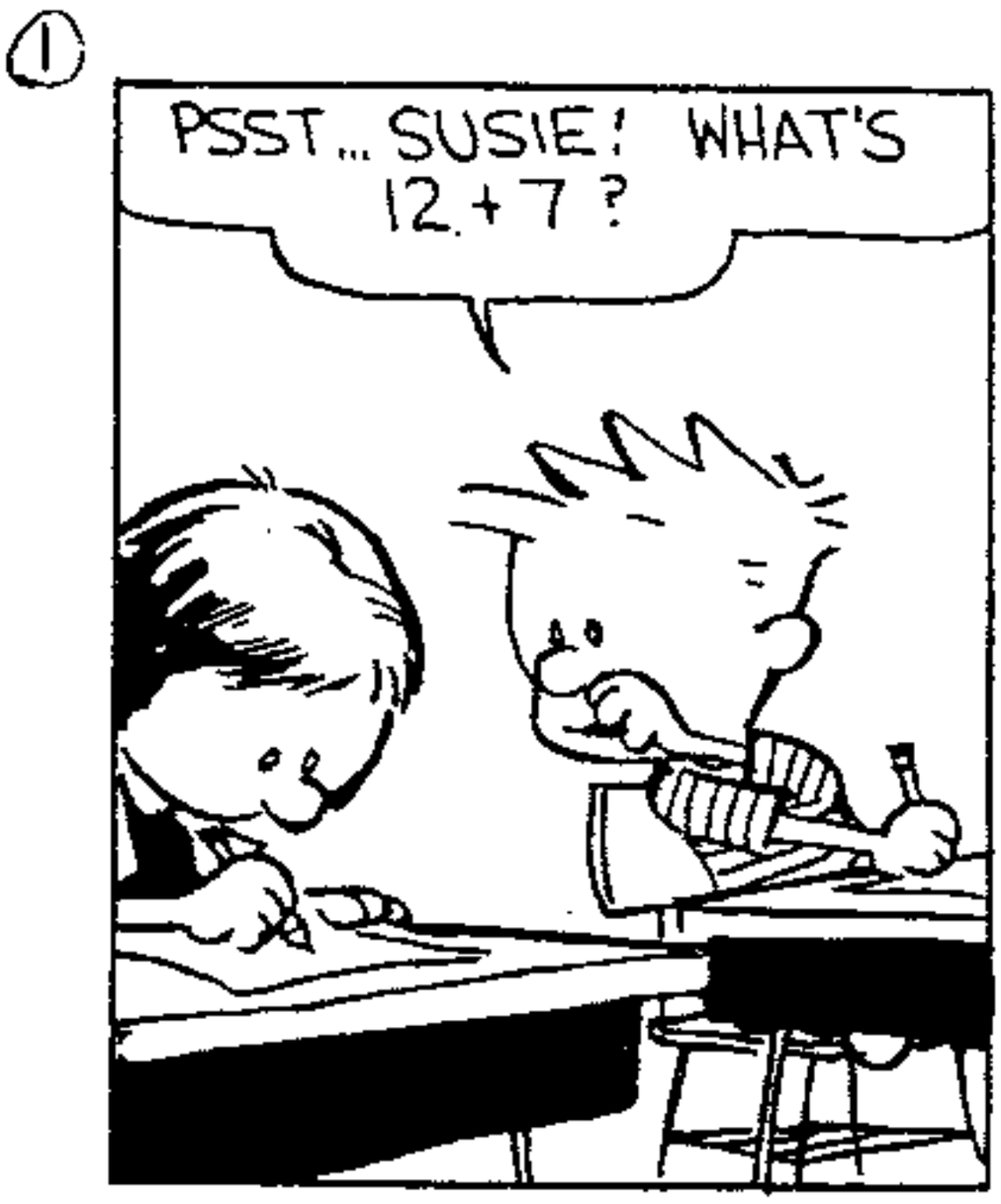

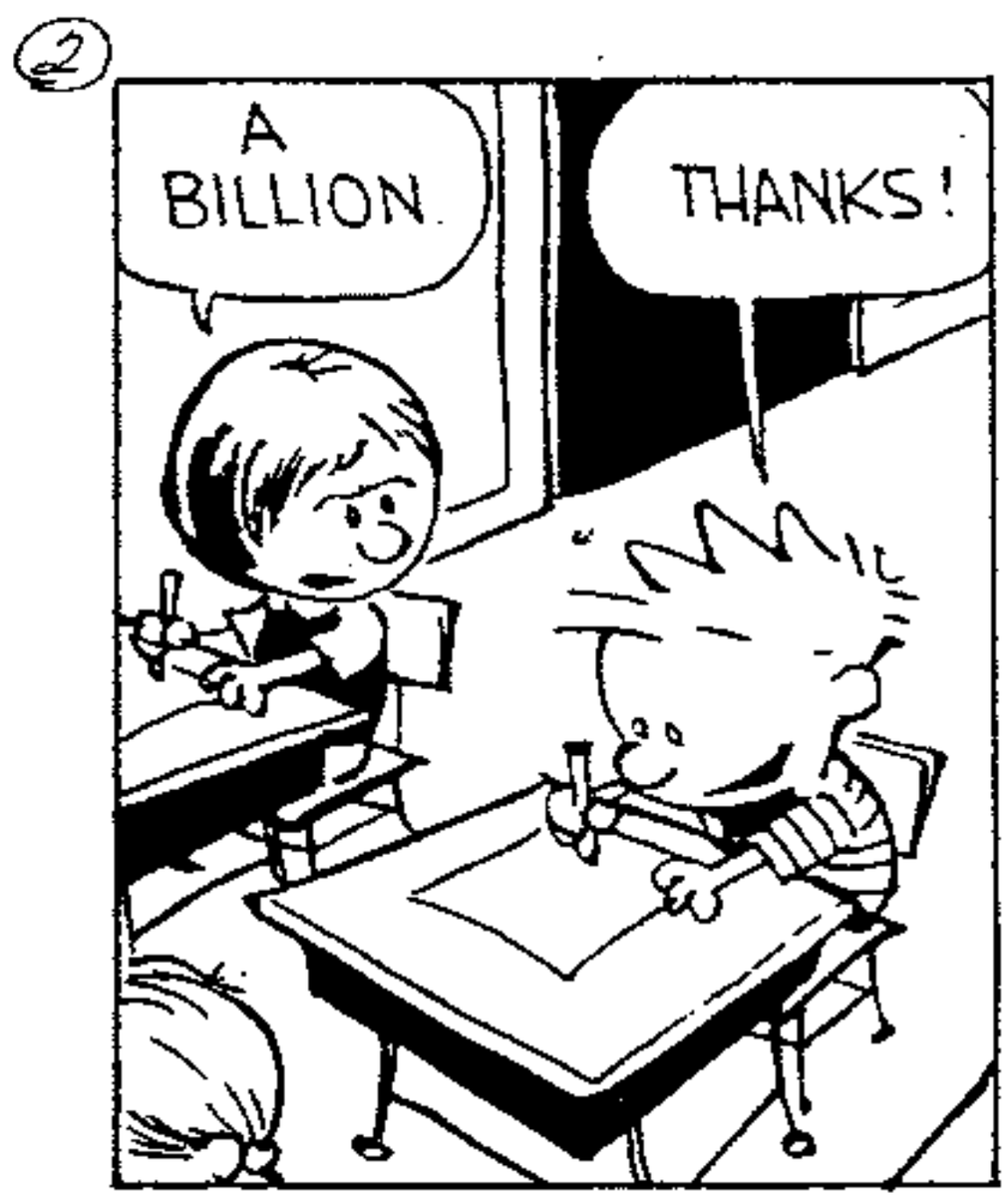

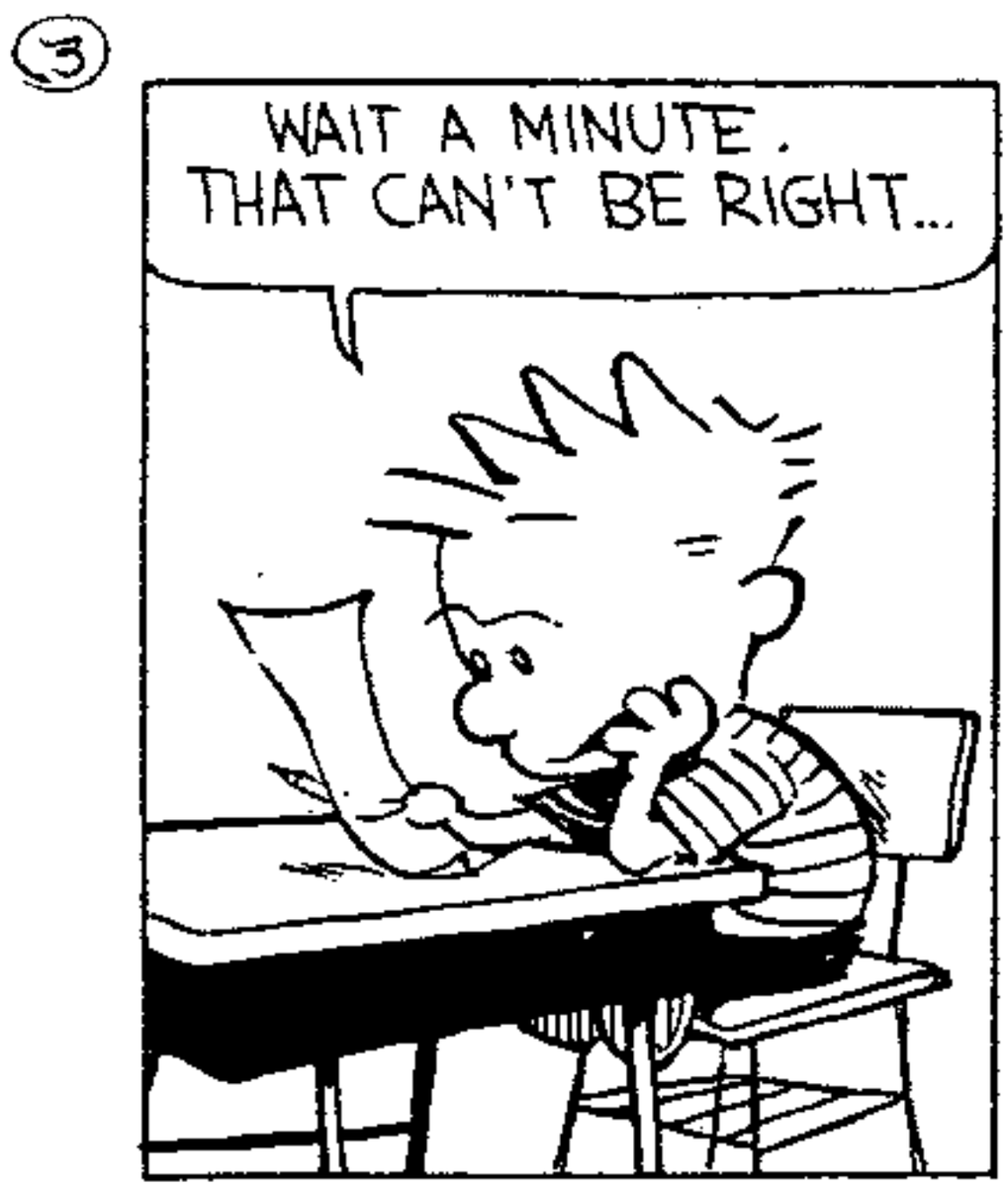

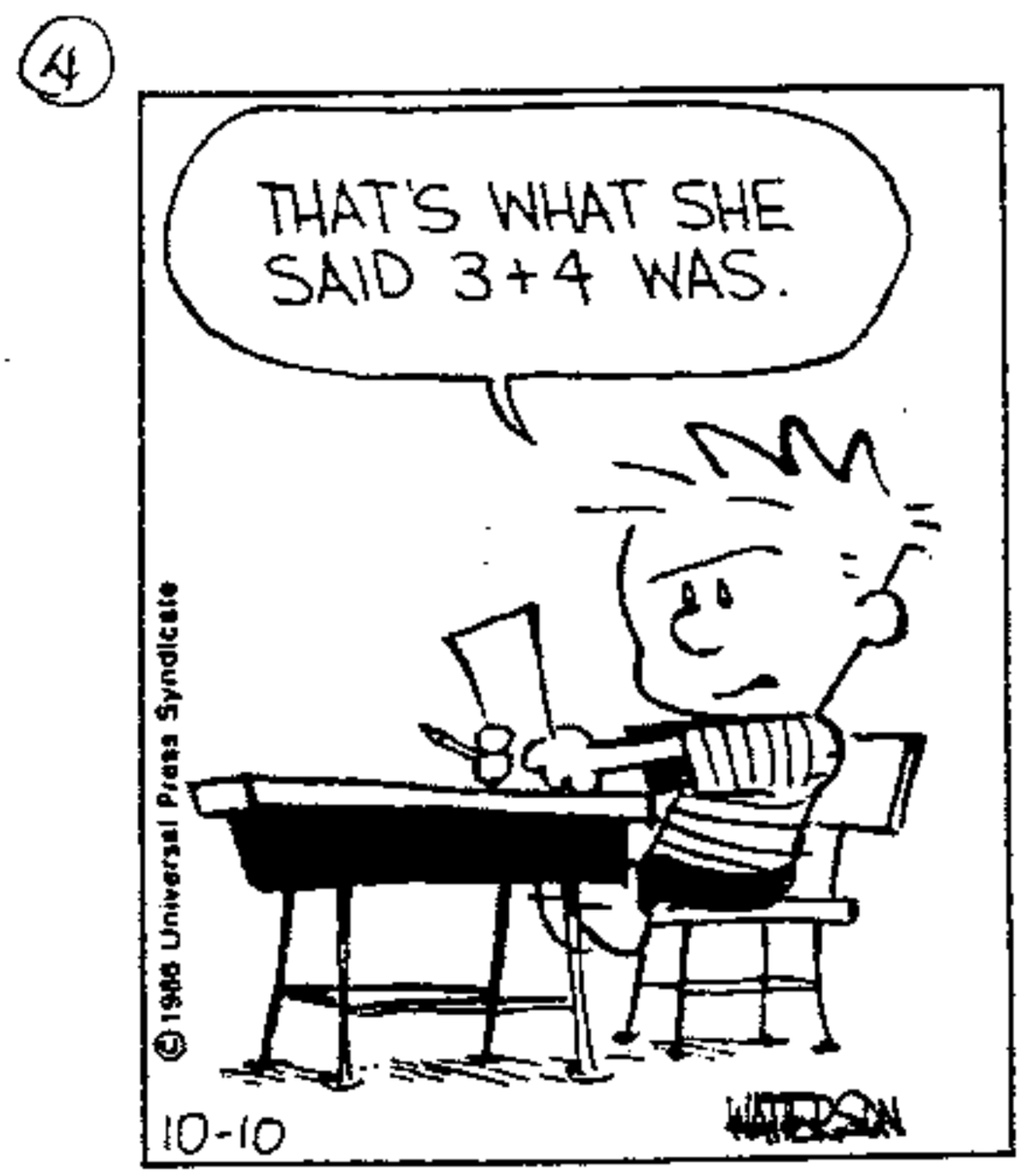

When solving numerical problems, always ask yourself whether your answer makes sense.

(Calvin and Hobbe